Counting Froggies

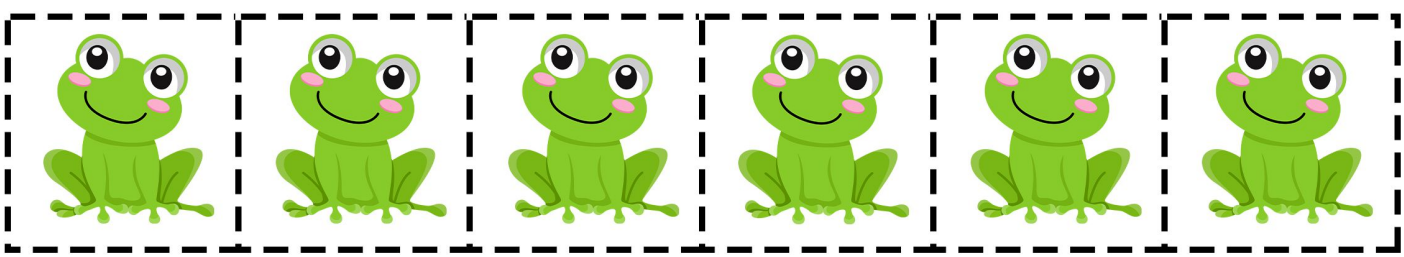

Directions: Cut out the number and frog squares. Use the squares and balance scale (page 3) to show how the number is the same as the amount of frogs on page 2.

1	2	3
4	5	6

For More Bilingual Educational Resources Visit **LearnWithMikey.com**

Counting Froggies

Directions: Cut out the number and frog squares on page 1. Use the squares and balance scale (page 3) to show how the number is the same as the amount of frogs.

2 = 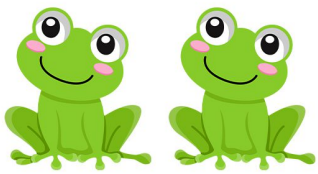	5 = 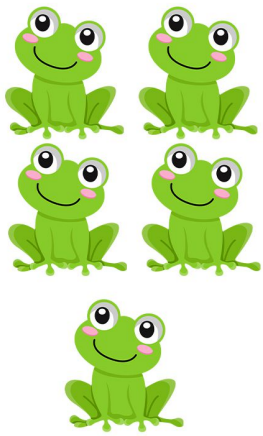
1 = 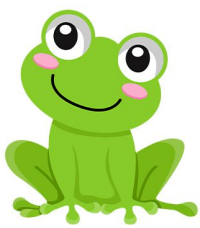	3 = 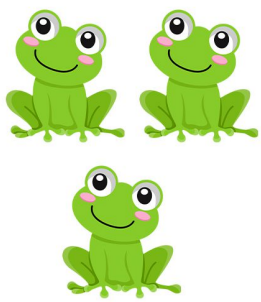
4 = 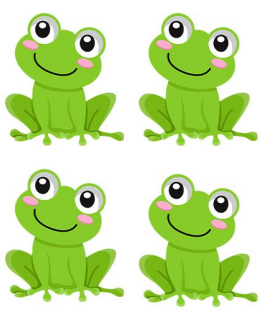	6 = 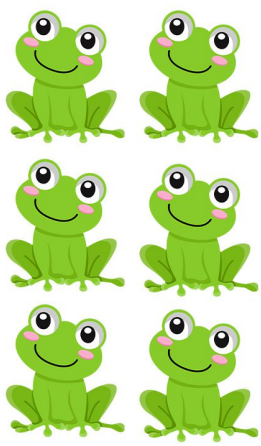

Counting Froggies

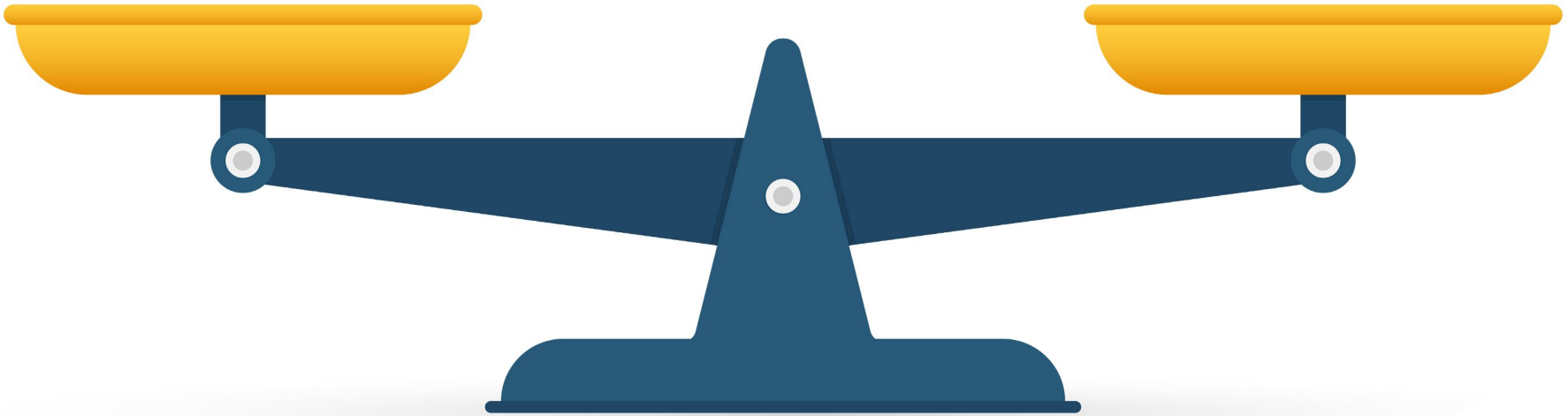

Directions: Cut out the number and frog squares on page 1. Use the squares and balance scale below to show how the number is the same as the amount of frogs on page 2.